



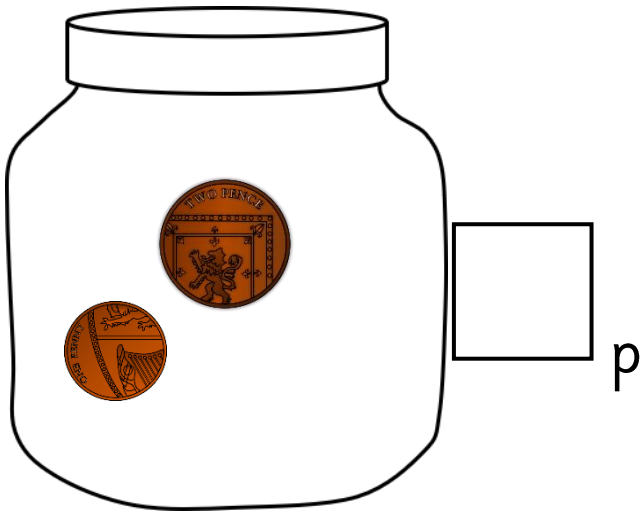

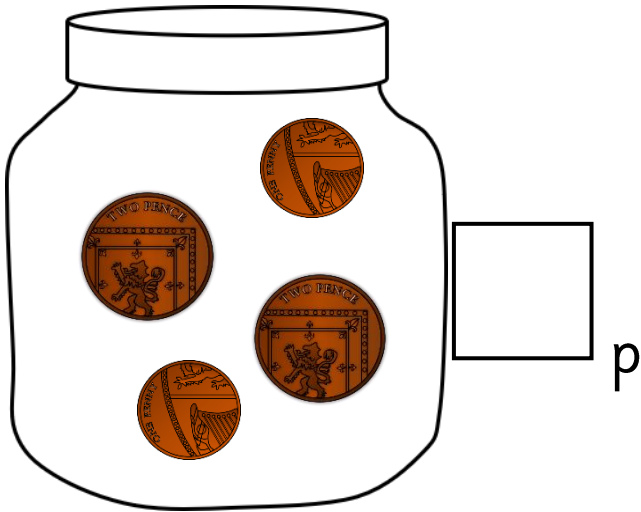
Name: _____

Date: _____

Using 1p and 2p



How many coins are in the jar?



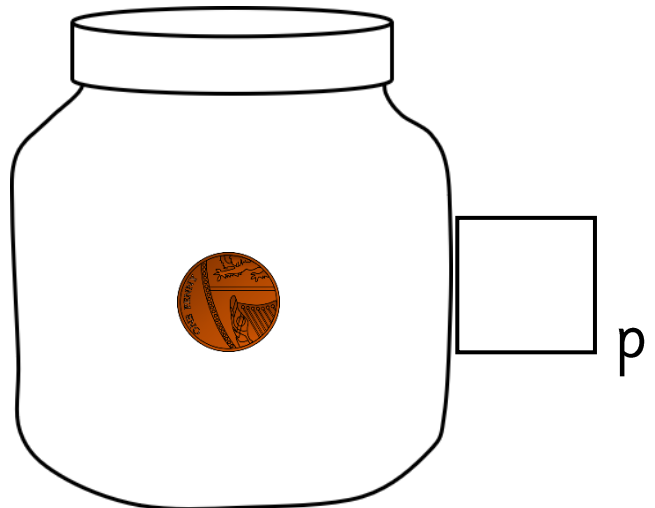

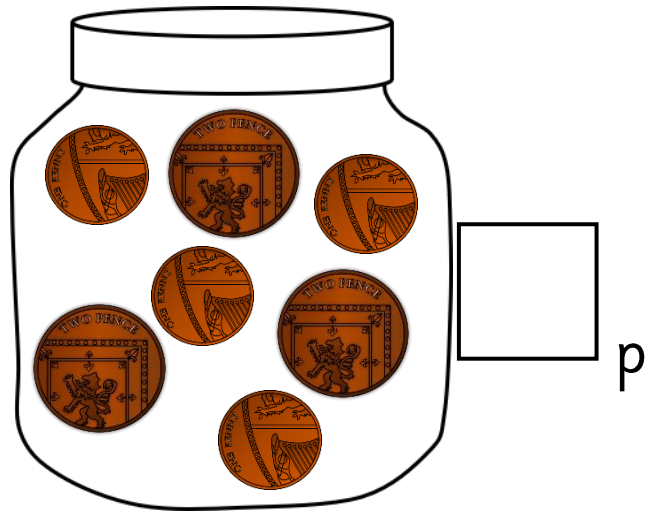
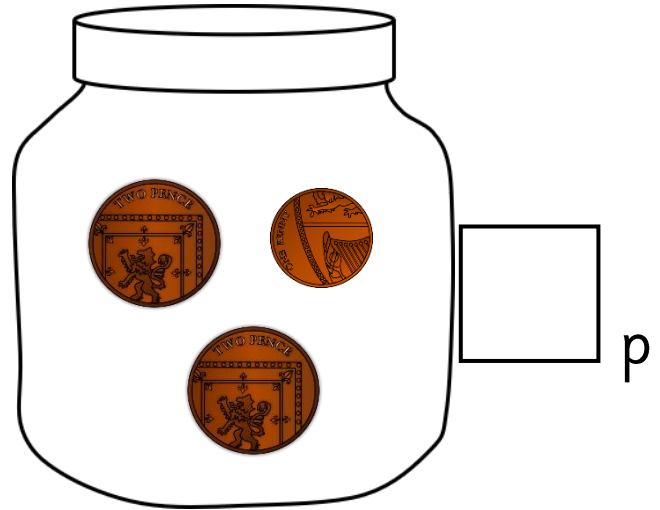
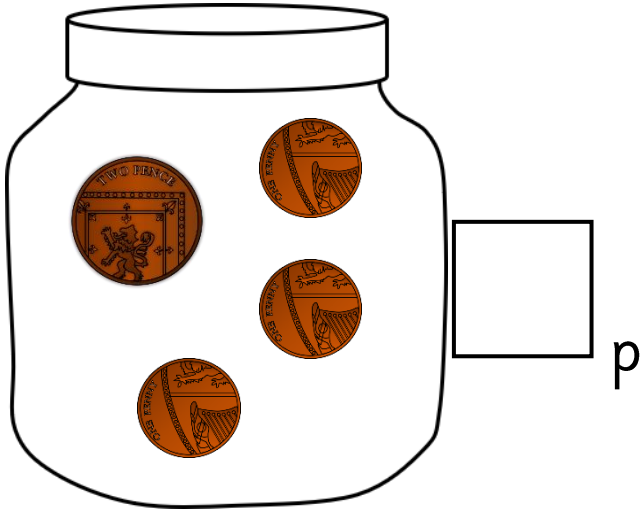
Name: _____

Date: _____

Using 1p and 2p



How many coins are in the jar?



Name: _____

Date: _____

Using 1p and 2p



How many coins are in the jar?

p

p

p

p

p

p



Name: _____

Date: _____

Using 1p and 2p



How many coins are in the jar?

p

A jar containing 10 coins: 7 two-pence coins and 3 one-pence coins.

p

A jar containing 15 coins: 10 two-pence coins and 5 one-pence coins.

p

A jar containing 12 coins: 9 two-pence coins and 3 one-pence coins.

p

A jar containing 10 coins: 7 one-pence coins and 3 two-pence coins.

p

A jar containing 10 coins: 6 two-pence coins and 4 one-pence coins.

p

A jar containing 15 coins: 10 two-pence coins and 5 one-pence coins.