


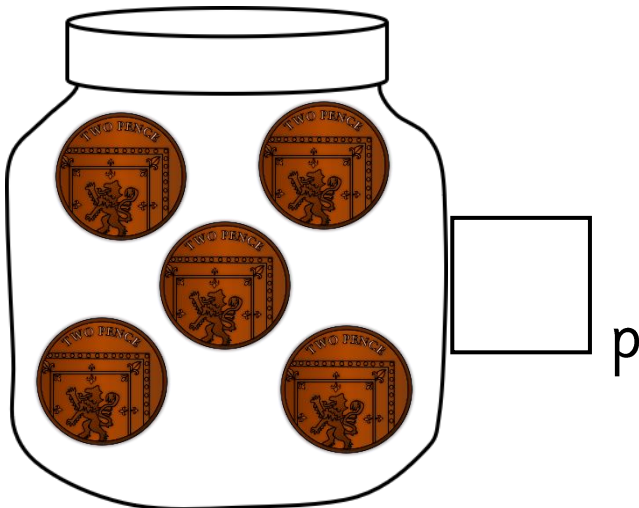




Name: _____

Date: _____

Using 2p



How many coins are in the jar?



Name: _____

Date: _____

Using 2p



How many coins are in the jar?

