Copyright Reserved © play!

play! Problem Solving: Groups

1.

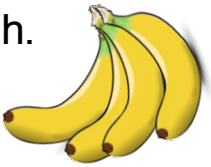

There are 4 bananas in one bunch.

How many bananas are there in:

a)

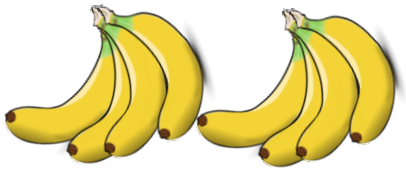

2 bunches?

_____ × _____ = _____

b)

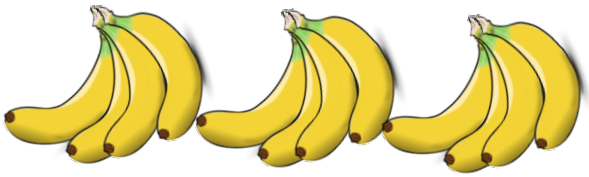

3 bunches?

_____ × _____ = _____

c) 10 bunches?

_____ × _____ = _____

d) 12 bunches?

_____ × _____ = _____

2.

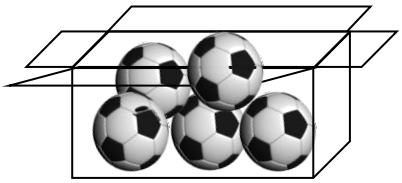

Five soccer balls can fit into one box.

How soccer balls can fit into:

a)

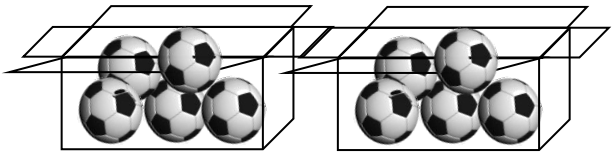

2 boxes?

_____ × _____ = _____

b)

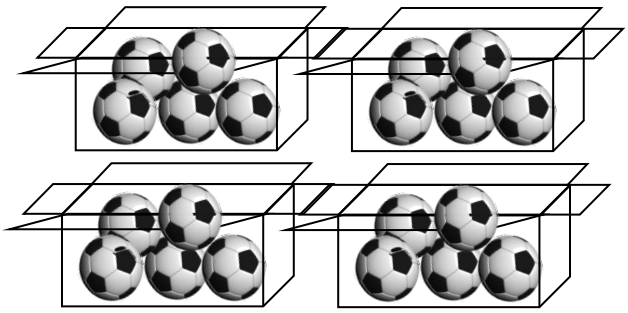

4 boxes?

_____ × _____ = _____

c) 8 boxes?

_____ × _____ = _____

or _____ × _____ = _____

d) 16 boxes?

_____ × _____ = _____

or _____ × _____ = _____